MATH 1553-A
MIDTERM EXAMINATION 1

Name		**Section**	

Please **read all instructions** carefully before beginning.

- Each problem is worth 10 points. The maximum score on this exam is 50 points.
- You have 50 minutes to complete this exam.
- There are no aids of any kind (notes, text, calculator, etc.) allowed.
- Please show your work.
- You may cite any theorem proved in class or in the sections we covered in the text.
- Good luck!

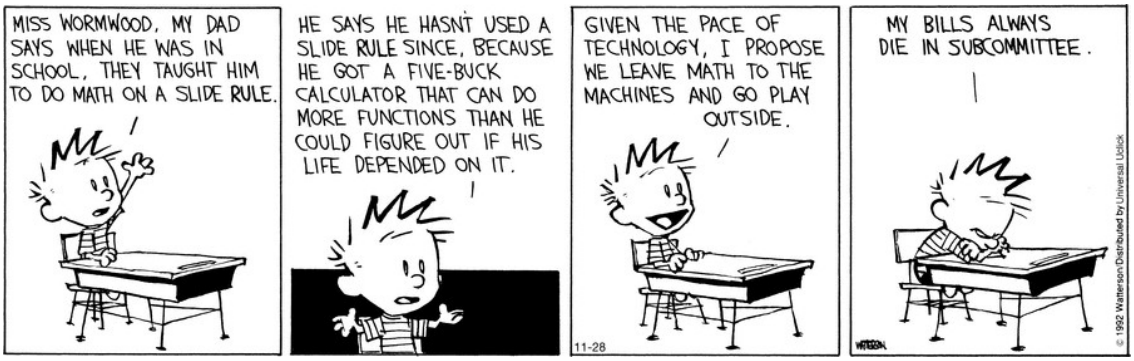

Scoring Page

Please do not write on this page.

1	2	3	4	5	Total

Problem 1.

[2 points each]

In parts (c) and (e), A denotes an $m \times n$ matrix (m rows and n columns), and in (e), b is a vector in $\mathbf{R}^m$. In (b)–(e), circle **T** if the statement is necessarily true, and circle **F** otherwise.

a) What is the best way to describe the solution set of the equation $x + 2y - z = 0$?

a line in $\mathbf{R}^2$ a line in $\mathbf{R}^3$ a plane in $\mathbf{R}^2$ a plane in $\mathbf{R}^3$

b) **T** **F** The following matrix has three pivots:

$$\left(\begin{array}{ccc|c} 1 & 7 & 2 & 4 \\ 0 & 0 & 1 & -2 \\ 0 & 0 & 0 & 15 \end{array}\right)$$

c) **T** **F** It is possible for the matrix equation $Ax = 0$ to be inconsistent.

d) **T** **F** The following matrix corresponds to a linear system with one free variable:

$$\left(\begin{array}{ccc|c} 1 & 7 & 2 & 4 \\ 0 & 0 & 1 & -2 \\ 0 & 0 & 0 & 0 \\ 0 & 0 & 0 & 0 \end{array}\right)$$

e) **T** **F** The solution set of $Ax = b$ is empty or it is a translate of a span in $\mathbf{R}^m$.

Problem 2.

Consider the following system of linear equations:

$$\begin{aligned} 2x + y + 12z &= 1 \\ x + 2y + 9z &= -1. \end{aligned}$$

a) [1 point] Write the system as a vector equation.

b) [1 point] Write the system as a matrix equation.

c) [1 point] Write the system as an augmented matrix.

d) [4 points] Find the solution set in parametric vector form.

e) [3 points] Draw a picture of the solution set.

Problem 3.

Consider the following vectors:

$$v_1 = \begin{pmatrix} 17 \\ -3 \\ 24 \end{pmatrix} \qquad v_2 = \begin{pmatrix} 7/2 \\ 0 \\ \pi \end{pmatrix}.$$

a) [4 points] Describe $\mathrm{Span}\{v_1, v_2\}$ geometrically: "it is a $\boxed{}$ in $\mathbf{R}^{\boxed{}}$."

b) [6 points] Find a matrix A with three rows, with the property that the matrix equation $Ax = b$ is consistent if and only if b is in $\mathrm{Span}\{v_1, v_2\}$.

Problem 4.

[5 points each]

a) Is $\begin{pmatrix} -1 \\ -5 \\ 12 \\ 4 \end{pmatrix}$ in Span $\left\{ \begin{pmatrix} 1 \\ 3 \\ 4 \\ 2 \end{pmatrix}, \begin{pmatrix} 2 \\ 7 \\ 0 \\ 1 \end{pmatrix} \right\}$?

b) Find a vector in $\mathbf{R}^3$ that is not in Span $\left\{ \begin{pmatrix} 1 \\ 0 \\ 1 \end{pmatrix}, \begin{pmatrix} 0 \\ 0 \\ 1 \end{pmatrix} \right\}$.

Problem 5.

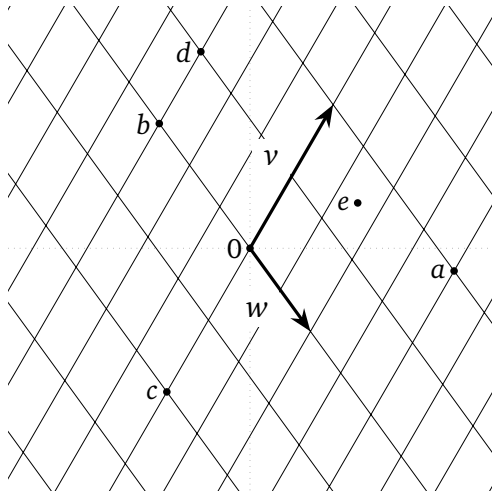

[5 points each]

Consider the following picture of two vectors v, w:

a) For each of the labeled points, estimate the coefficients x, y such that the linear combination $xv + yw$ is the vector ending at that point.

$$\_\_\_\_\_\ v + \_\_\_\_\_\ w = a$$

$$\_\_\_\_\_\ v + \_\_\_\_\_\ w = b$$

$$\_\_\_\_\_\ v + \_\_\_\_\_\ w = c$$

$$\_\_\_\_\_\ v + \_\_\_\_\_\ w = d$$

$$\_\_\_\_\_\ v + \_\_\_\_\_\ w = e$$

b) Find two vectors p, q in $\mathbf{R}^2$ such that *none* of the points a, b, c, d, e is in $\mathrm{Span}\{p, q\}$.

You needn't show your work in this problem.

[Scratch work]